AussieChildcareNetwork.com

Visual Addition Worksheet

Child's Name: _____ **Age:** _____ **Date:** _____

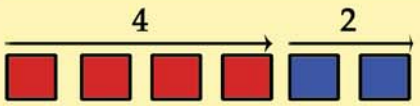

Encourage child to use the image to fill in the blanks of the addition problems below.

Example

4 + 2 = 6

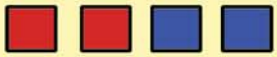

___ + ___ = ___

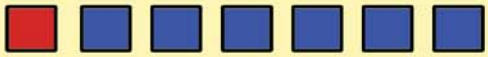

___ + ___ = ___

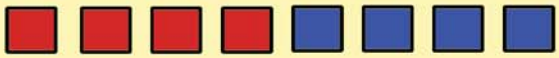

___ + ___ = ___

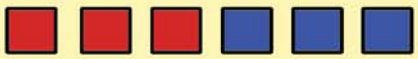

___ + ___ = ___

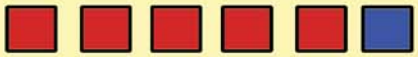

___ + ___ = ___

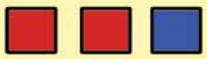

___ + ___ = ___

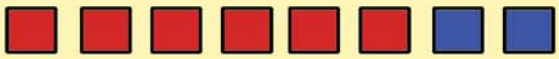

___ + ___ = ___

0	1	2	3	4	5	6	7	8	9

© AussieChildcareNetwork.com