AussieChildcareNetwork.com

Visual Division Worksheet

Child's Name: _____ **Age:** _____ **Date:** _____

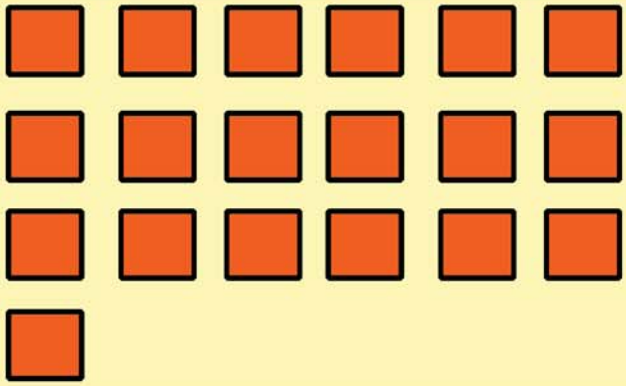

Encourage child to use the image below to circle the sets of numbers and solve the division problems.

19 ÷ 2 = ____

Remainder = ____

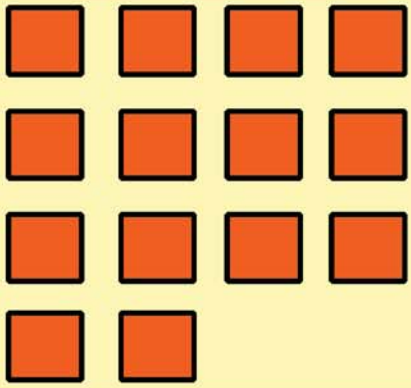

14 ÷ 4 = ____

Remainder = ____

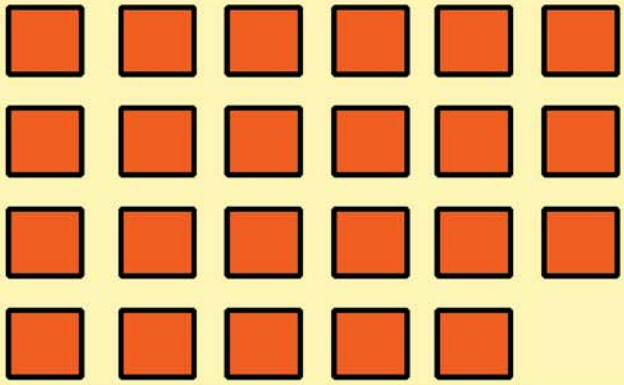

23 ÷ 6 = ____

Remainder = ____

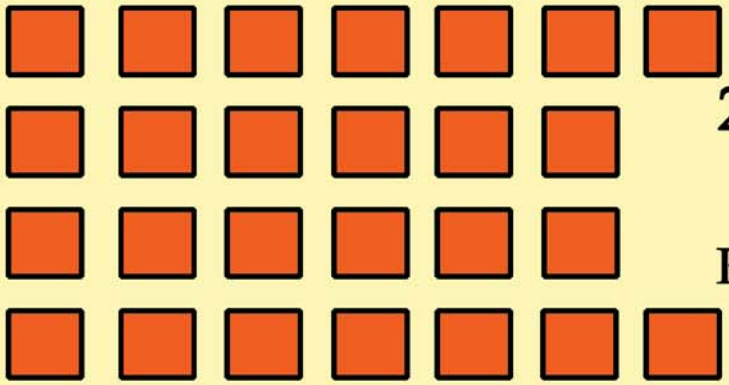

26 ÷ 9 = ____

Remainder = ____

© AussieChildcareNetwork.com