AussieChildcareNetwork.com

Visual Division Worksheet

Child's Name: _____ **Age:** _____ **Date:** _____

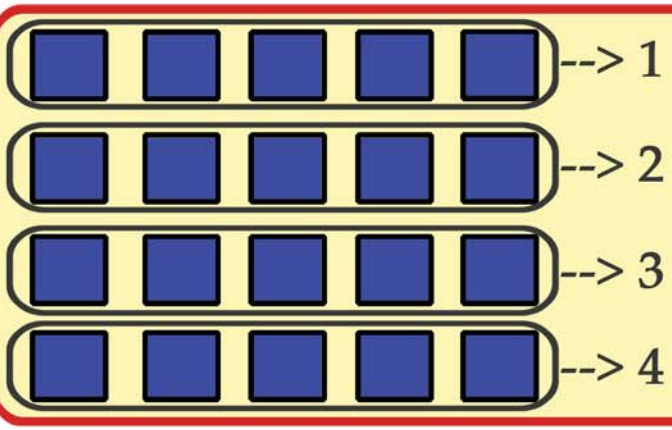

Encourage child to use the image below to circle the sets of numbers and solve the division problems.

Example

20 ÷ 5 = 4

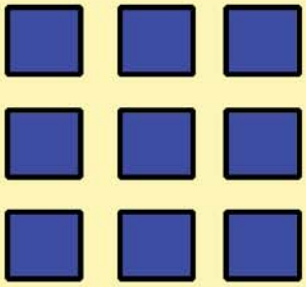

9 ÷ 3 = ___

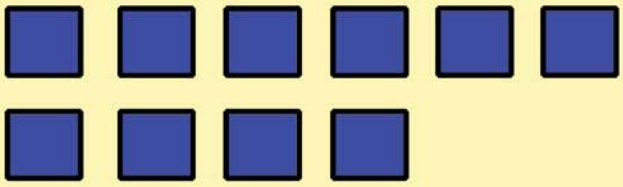

10 ÷ 2 = ___

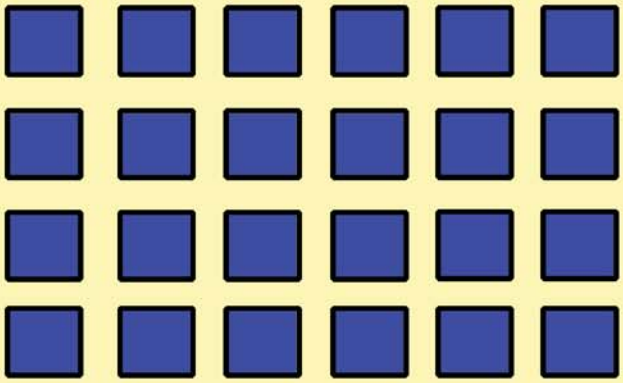

24 ÷ 6 = ___

© AussieChildcareNetwork.com