AussieChildcareNetwork.com

Visual Multiplication Worksheet

Child's Name: _____ **Age:** _____ **Date:** _____

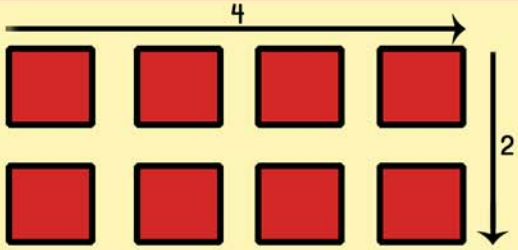

Encourage child to use the image to fill in the blanks of the multiplication problems below.

Example

4 x 2 = 8

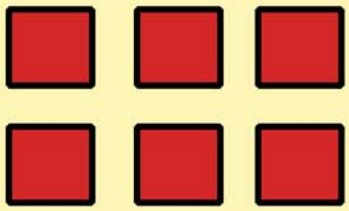

___ x ___ = ___

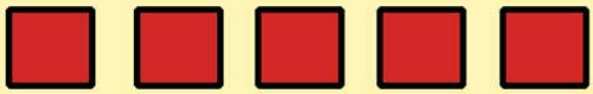

___ x ___ = ___

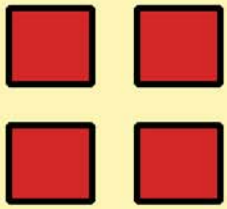

___ x ___ = ___

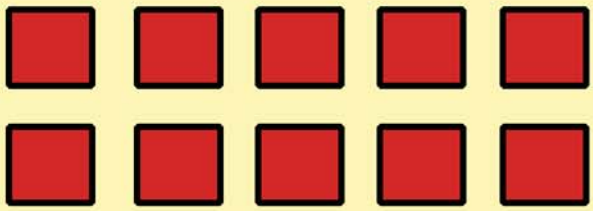

___ x ___ = ___

© AussieChildcareNetwork.com